4.MD.7

Angle Detectives

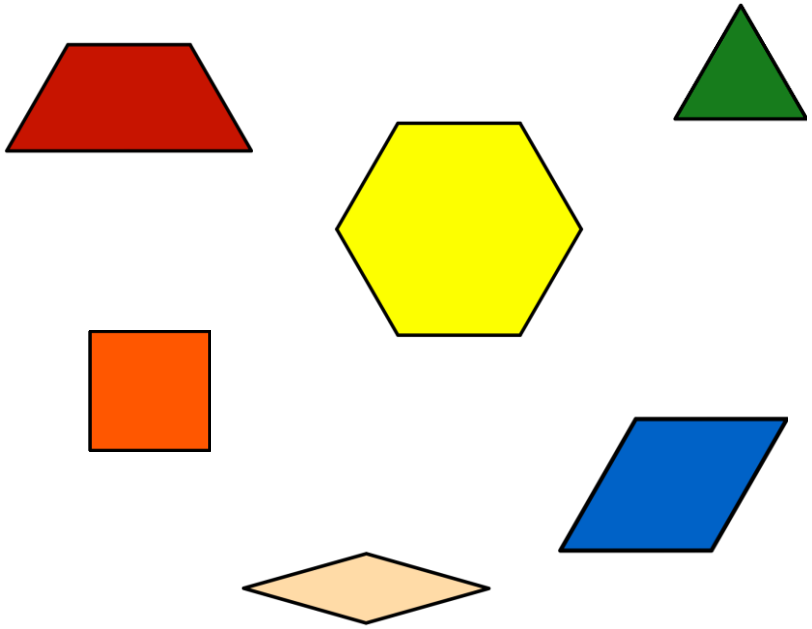

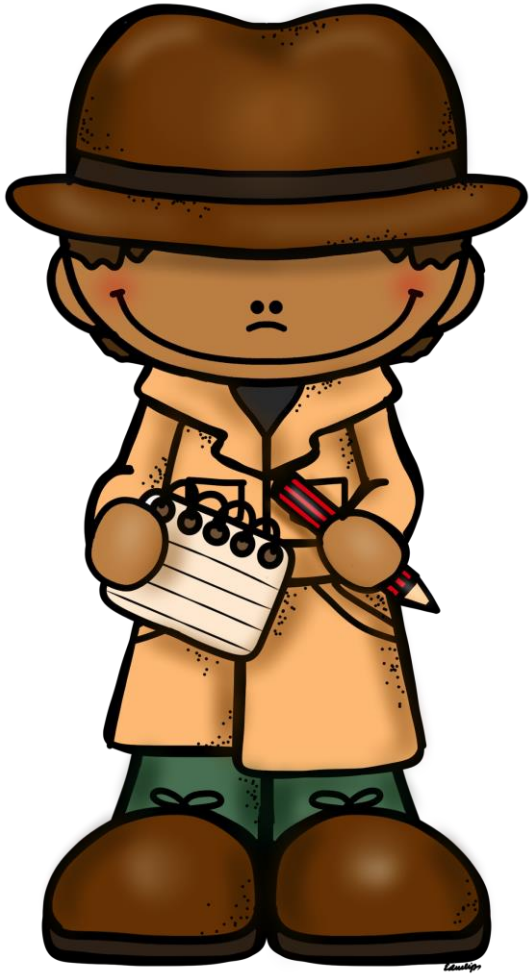

Adapted from Howard County

Angle Detectives

Materials:

- Pattern blocks
- Recording sheet, paper, or math journal

Directions:

1) Your job as a detective is to determine the measurement of the interior angles of each pattern block. (There are 6 different pattern blocks.)
2) You may <u>**not**</u> use a protractor. You may only use your knowledge of angles and shapes.
3) Carefully, trace each pattern block. Write the measure of the angles below your picture.
4) On the back of the recording sheet or in your math journal, explain how you found the measure of the angles without using a protractor.

Name _____ Date _____

Recording Sheet - Angle Detectives

Graphics and Fonts

I'm Lovin' Lit

Emzy's Rigmarole MATH

kimberly geswein fonts kg

STICKY FOOT STUDIO

EDUCLIPS Clip Art